XÂY NHÀ CHO THỎ

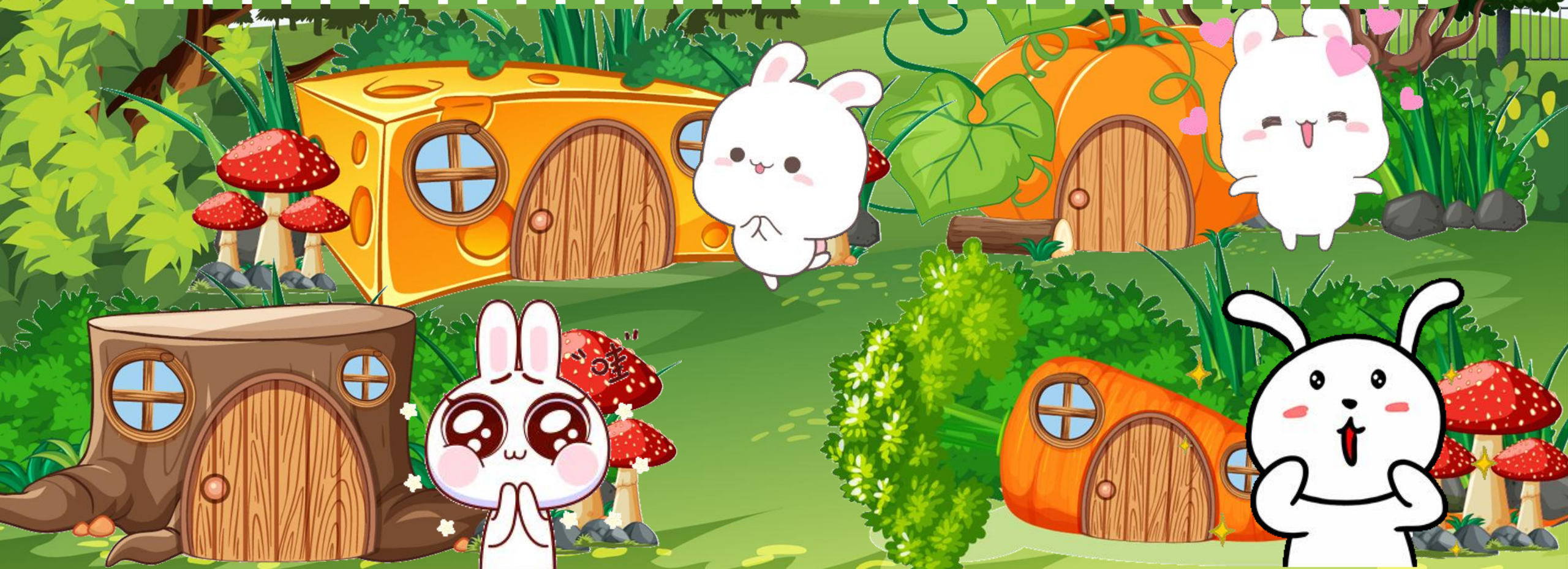

01 02 03 04

Học tiếp

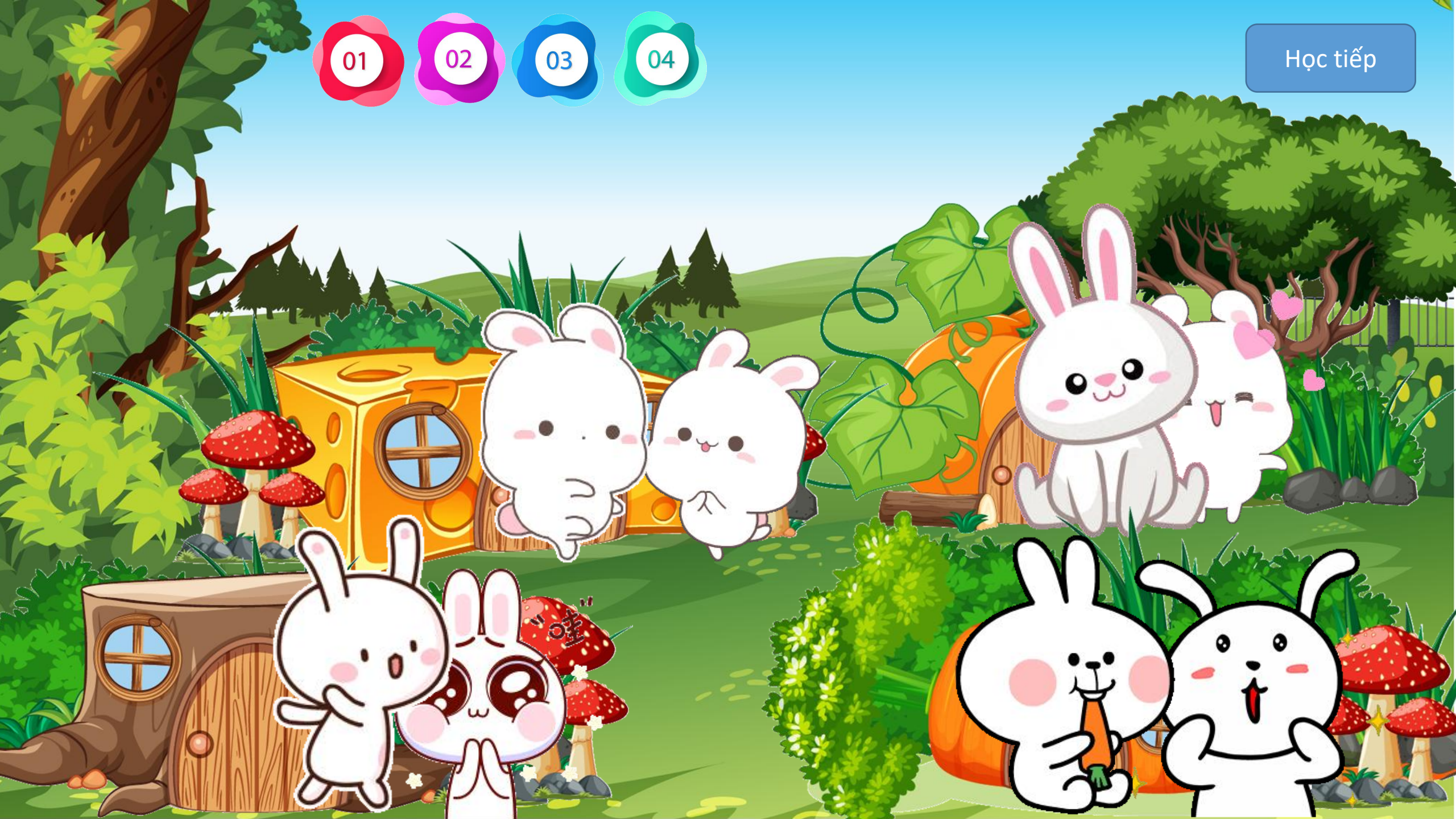

1. Điền dấu thích hợp: <, >, :

3…?...4

A. <

B. >

C. =

2. Điền dấu thích hợp: <, >, :

2…?...1

A. <

B. =

C. >

3.

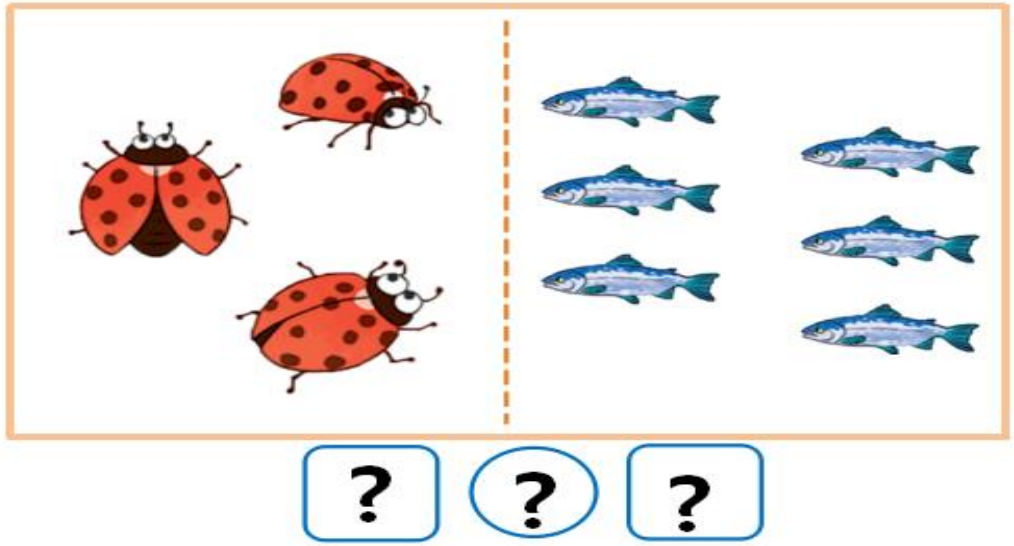

Lựa chọn phép tính đúng

A. 3 < 4

C. 4 < 6

B. 3 < 6

D. 3< 5

4.

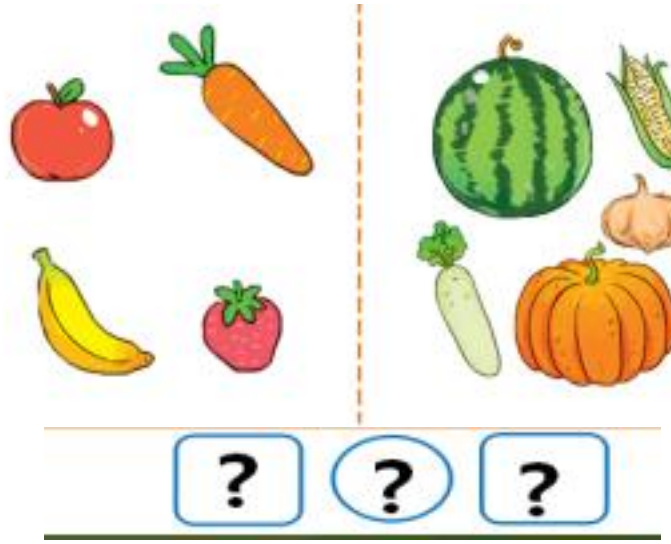

Lựa chọn phép tính đúng

A. 3 < 5

C. 4 > 5

B. 4 < 5

D. 3 > 5

CHỦ ĐỀ 1

Các số từ 1 đến 10

BÀI 5:

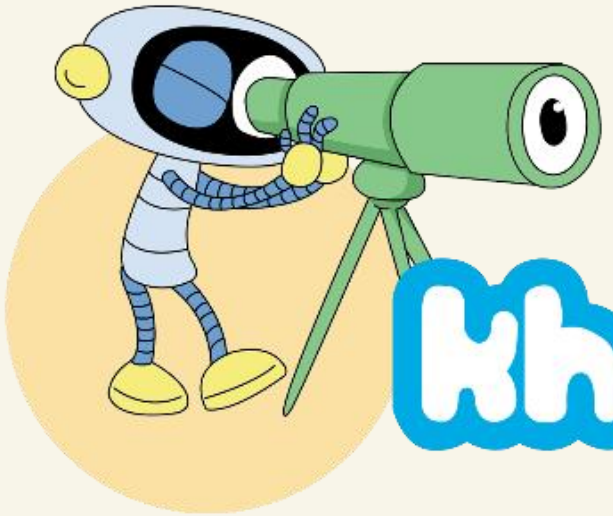

MẤY VÀ MẤY

Khám phá

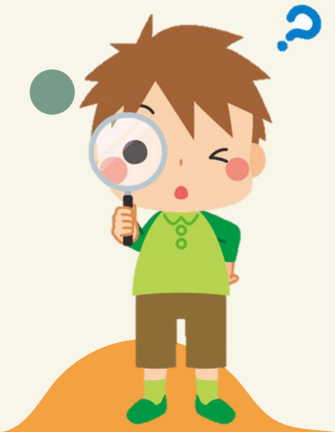

Khám phá

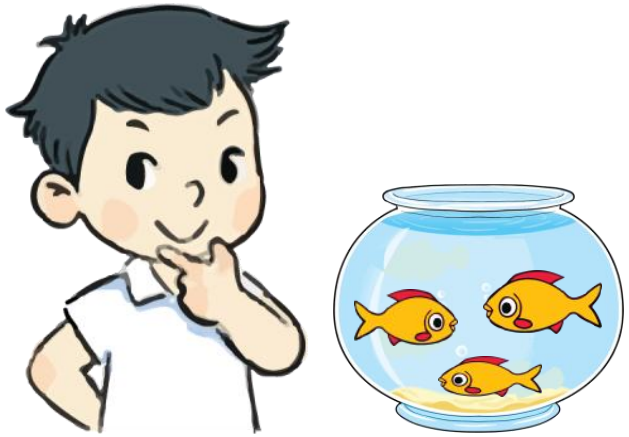

NAM CÓ: 3

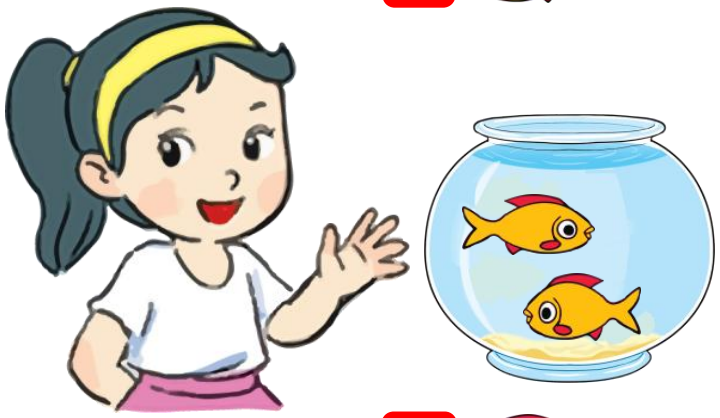

MAI CÓ: 2

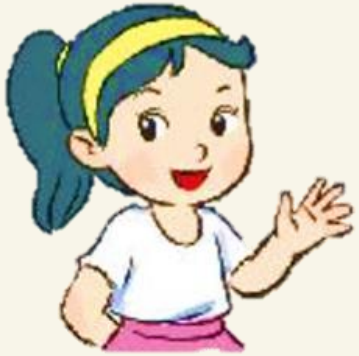

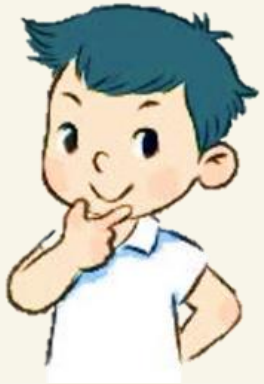

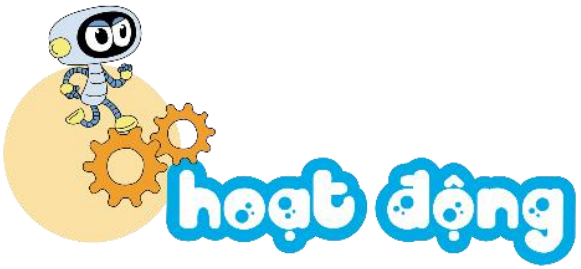

3 VÀ 2 ĐƯỢC 5

Khi đếm số cá ở cả hai bể, ta đã thực hiện “gộp số”.

1. Số ?

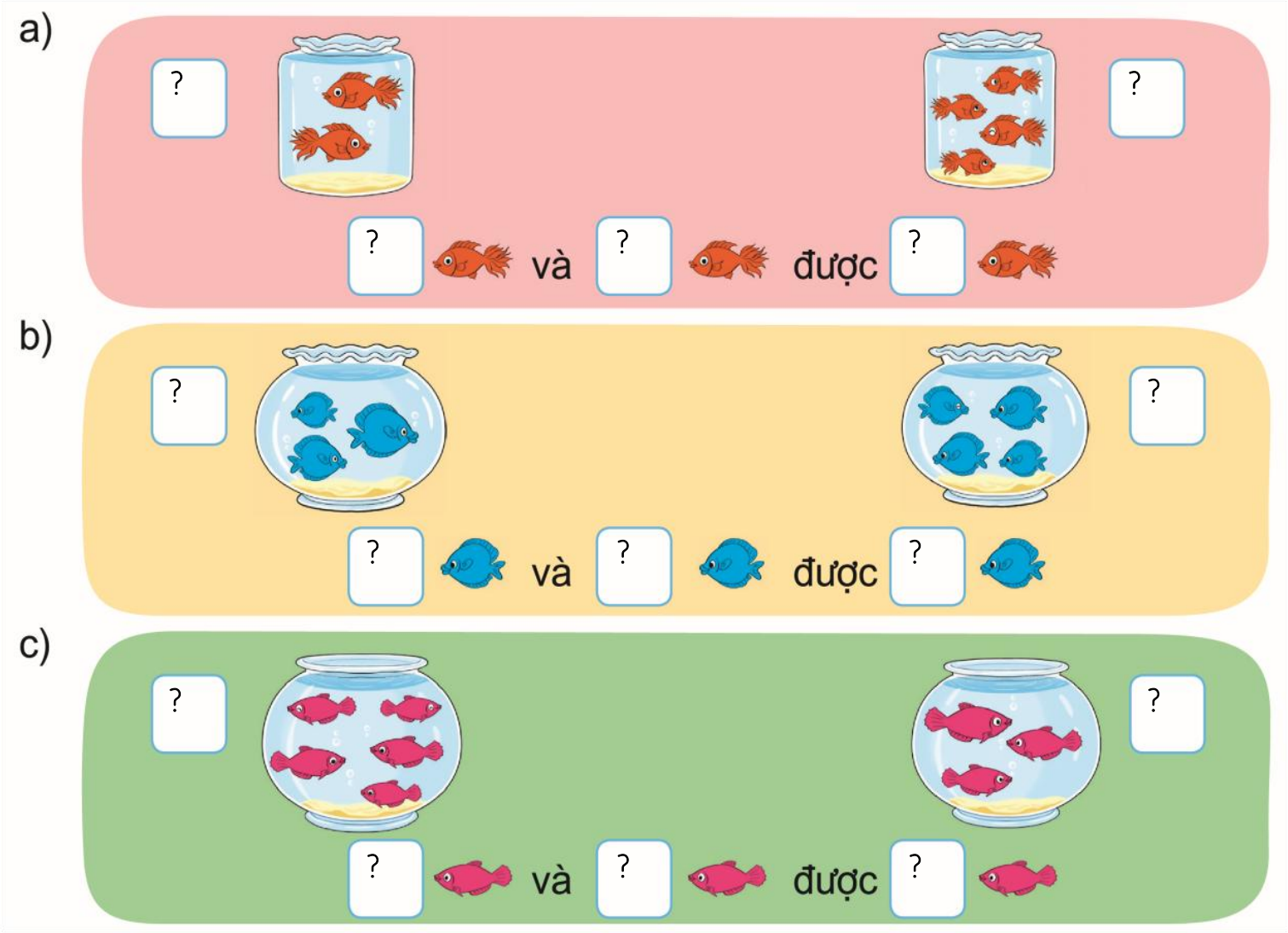

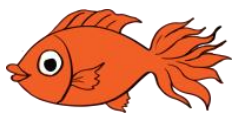

A)

2

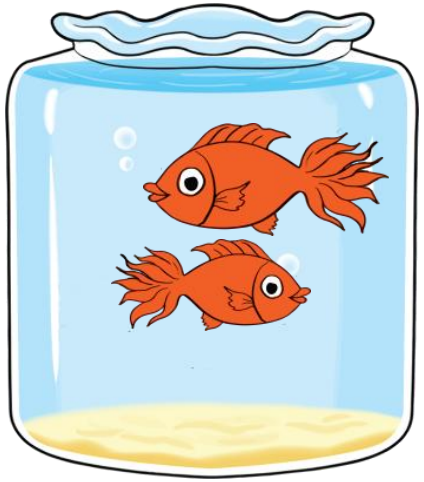

hoạt động

2 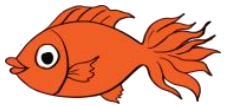 và 4 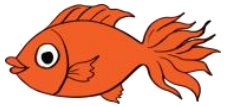 được 6 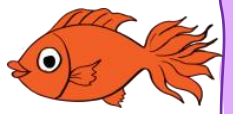

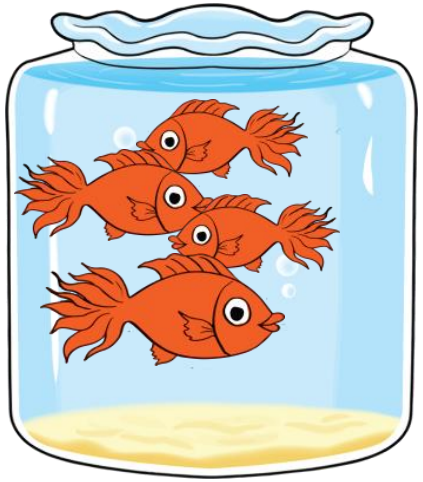

4

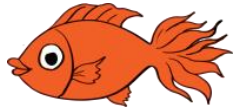

hoạt động

b)

3 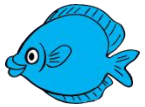 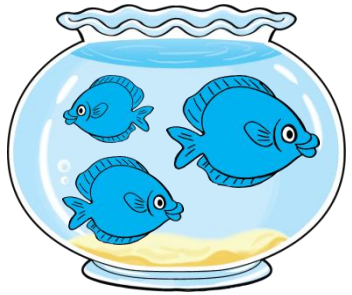

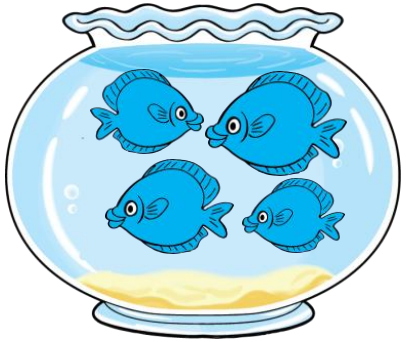 4 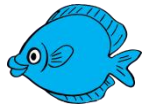

3 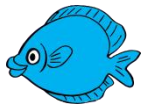 và 4 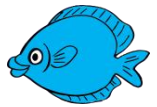 được 7 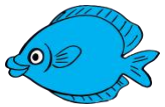

c)

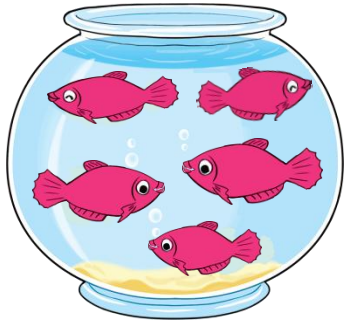

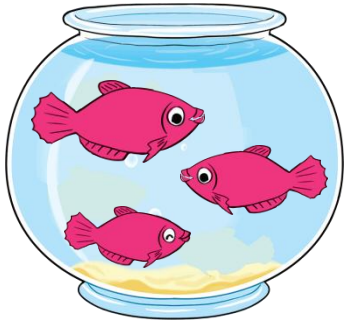

5

3

hoạt động

5 và 3 được 8

hoạt động

2. Số ?

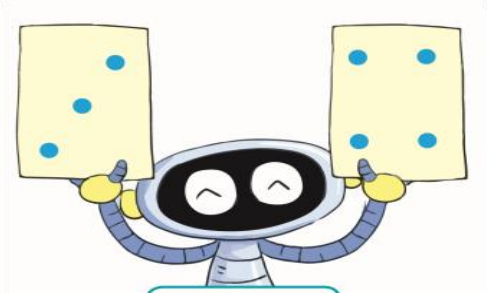

?

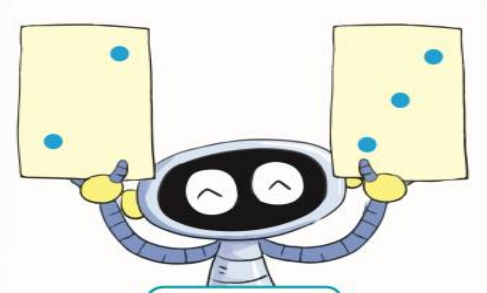

?

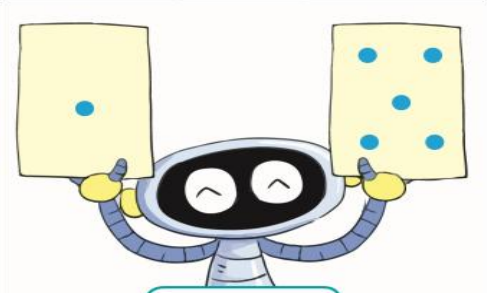

?

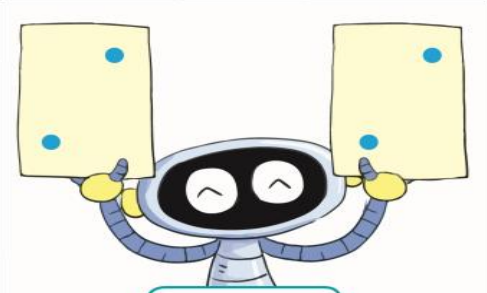

?

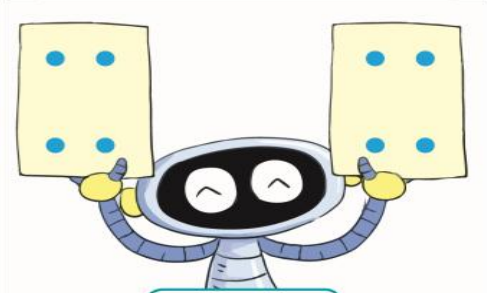

?

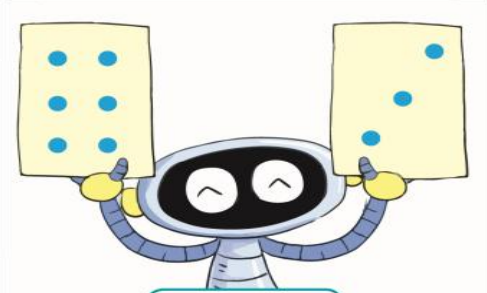

?

hoạt động

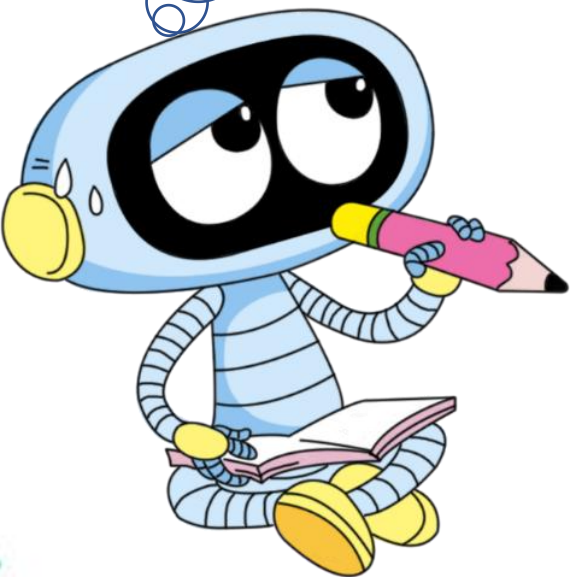

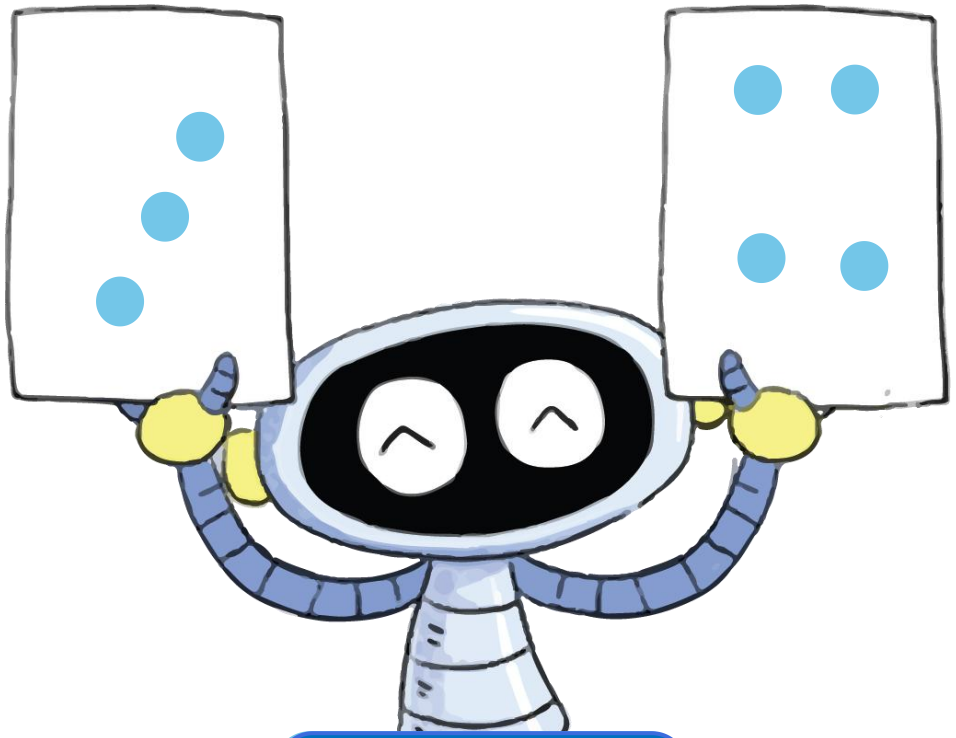

Đố các bạn có bao nhiêu chấm bi trong hình?

7

hoạt động

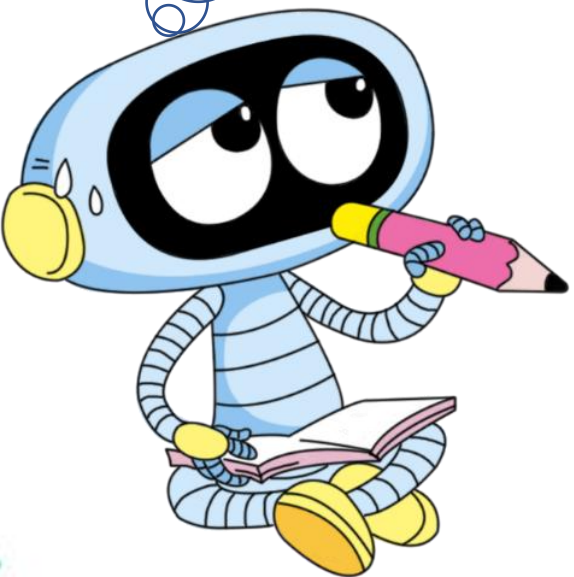

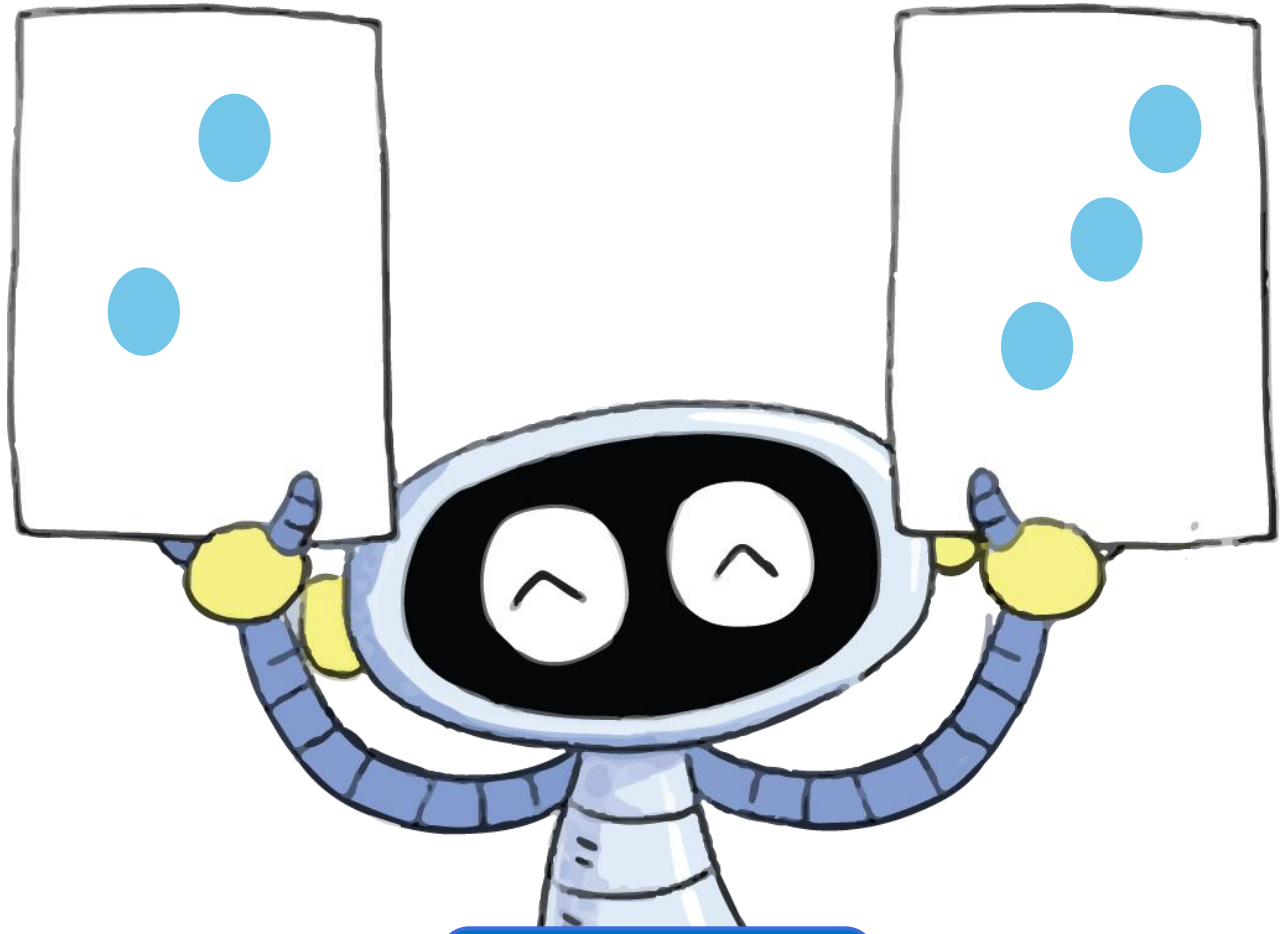

Đố các bạn có bao nhiêu chấm bi trong hình?

5

hoạt động

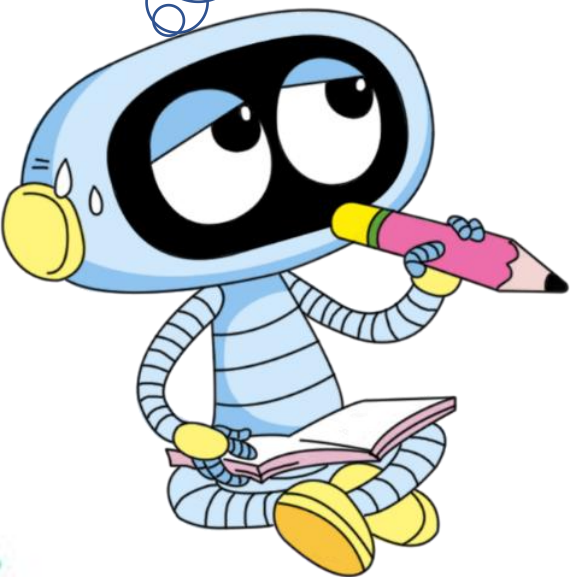

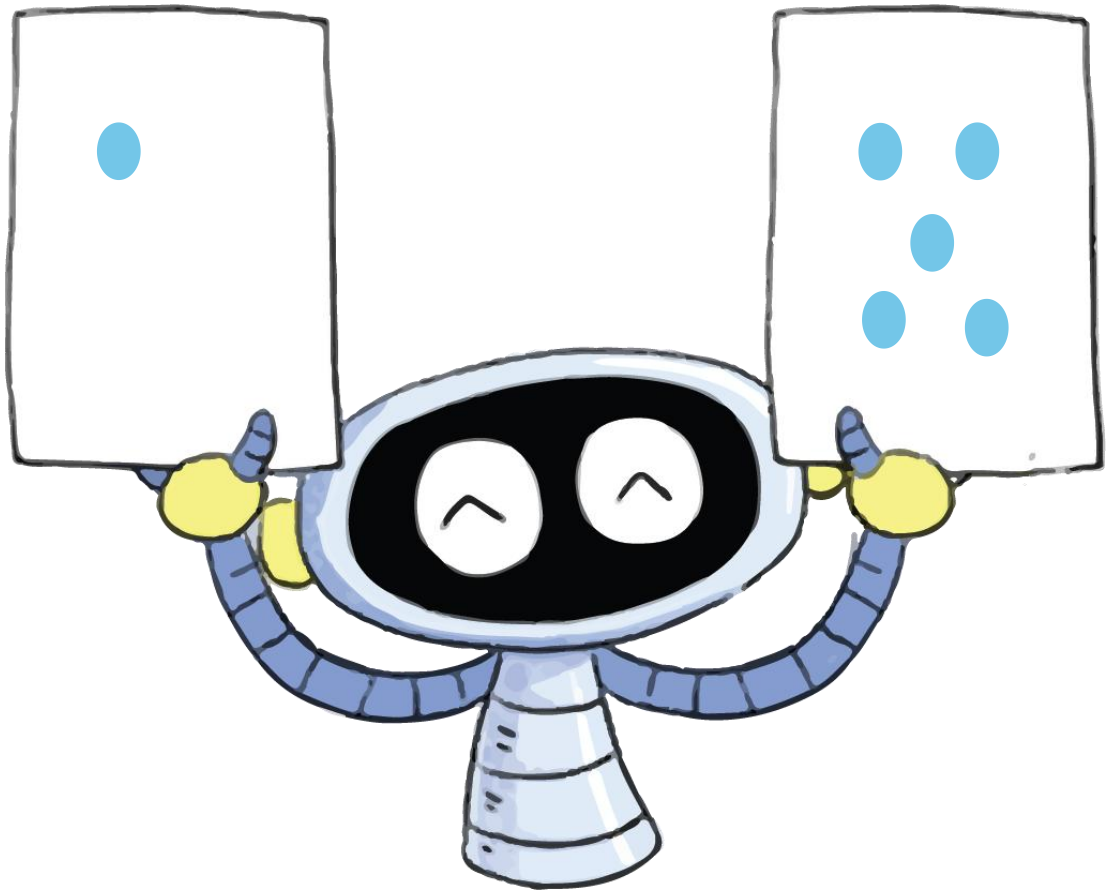

Đố các bạn có bao nhiêu chấm bi trong hình?

6

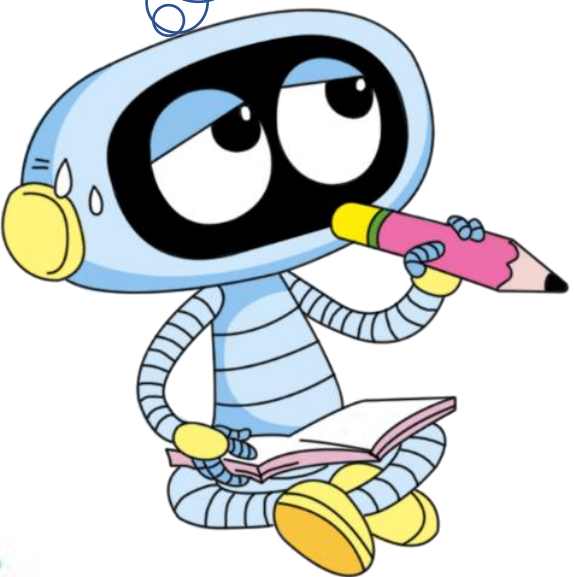

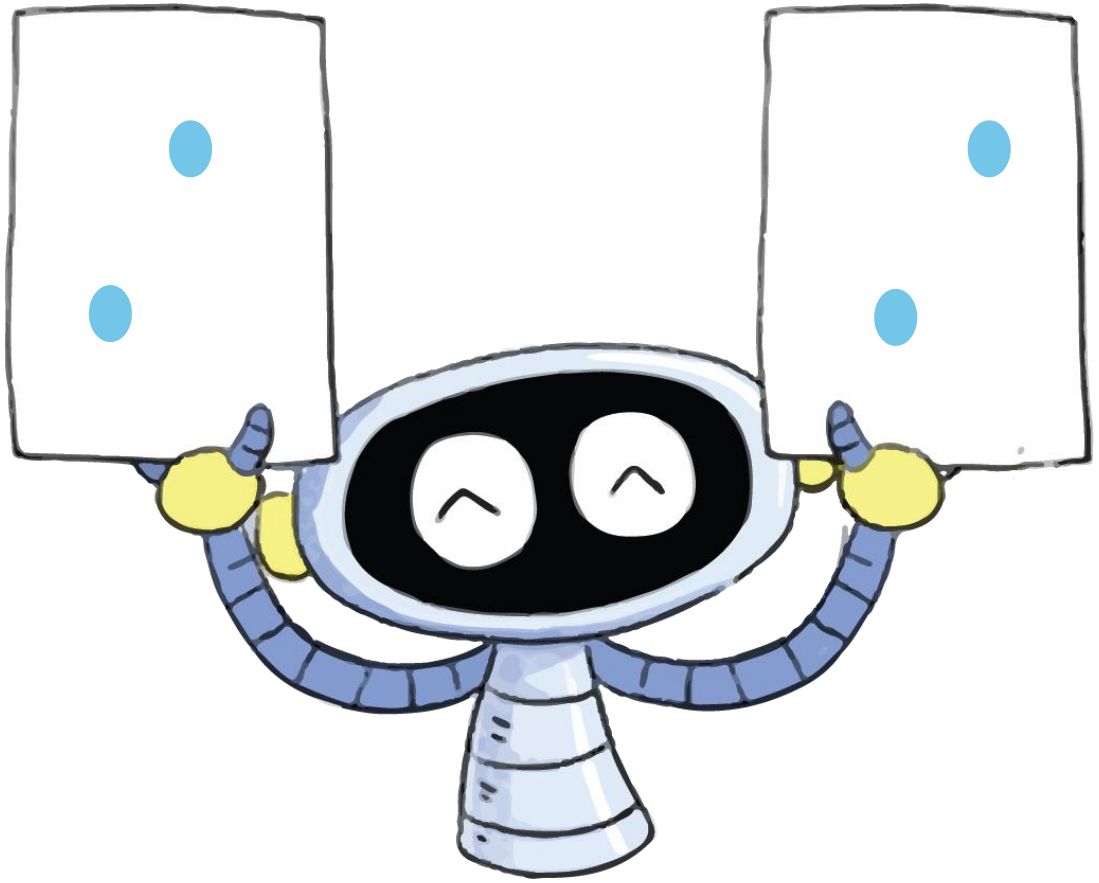

hoạt động

Đố các bạn có bao nhiêu chấm bi trong hình?

4

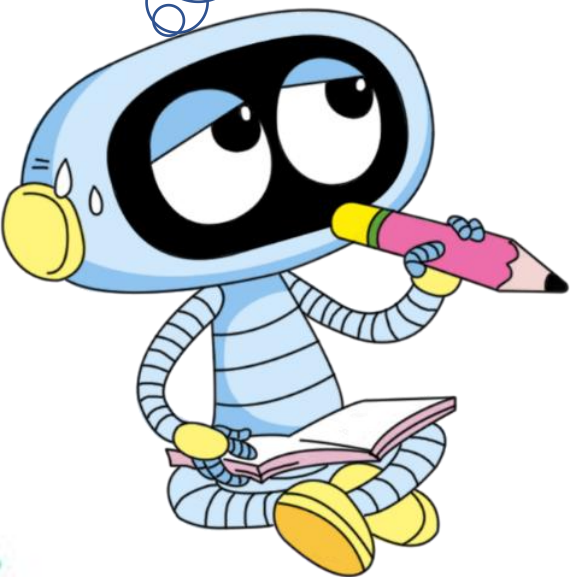

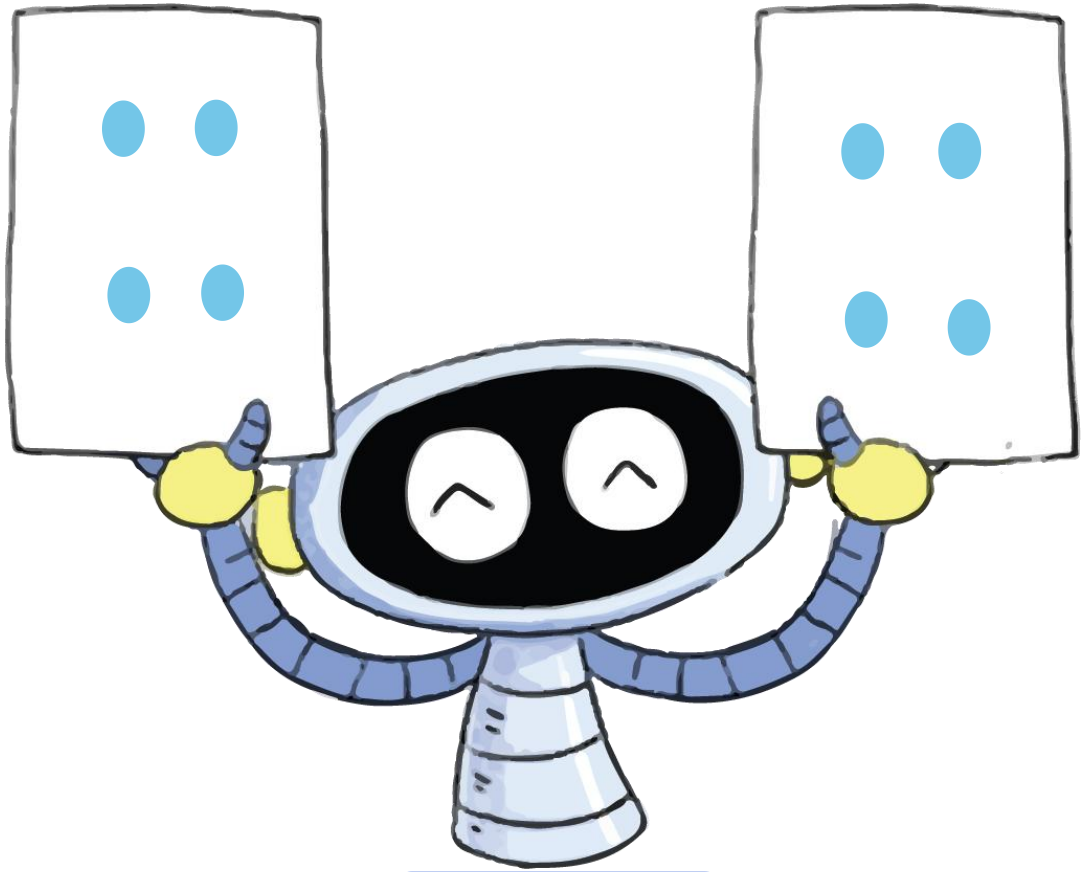

hoạt động

Đố các bạn có bao nhiêu chấm bi trong hình?

8

hoạt động

Đố các bạn có bao nhiêu chấm bi trong hình?

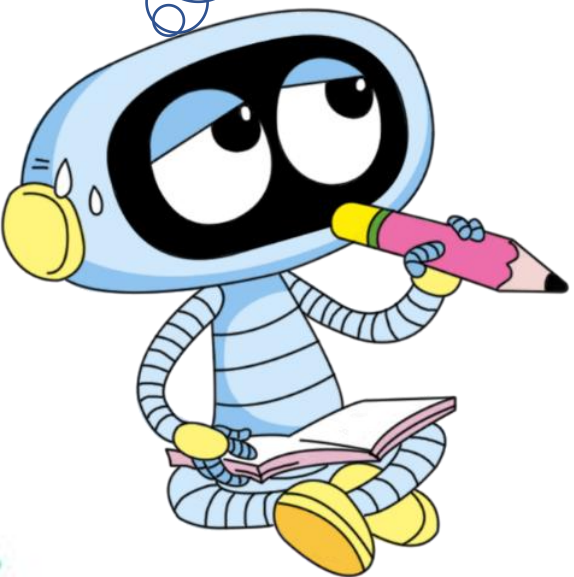

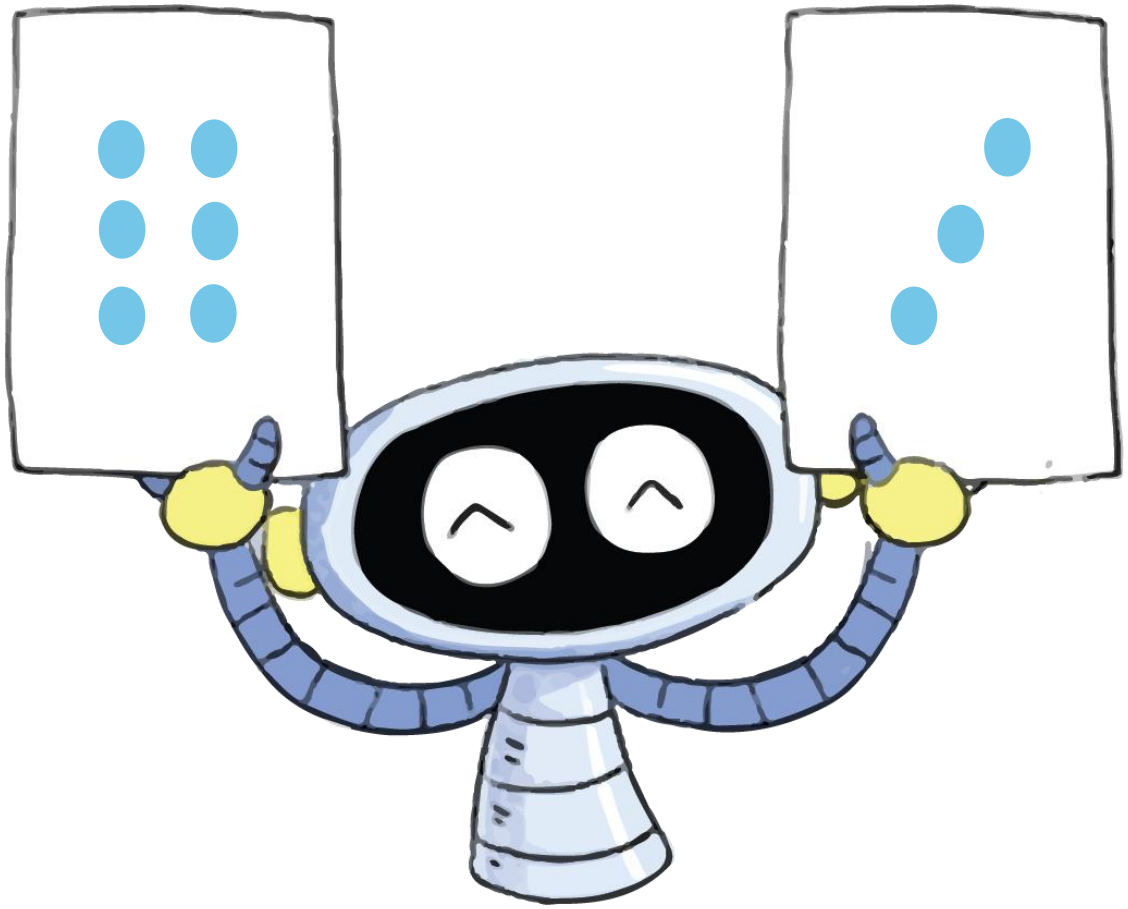

9

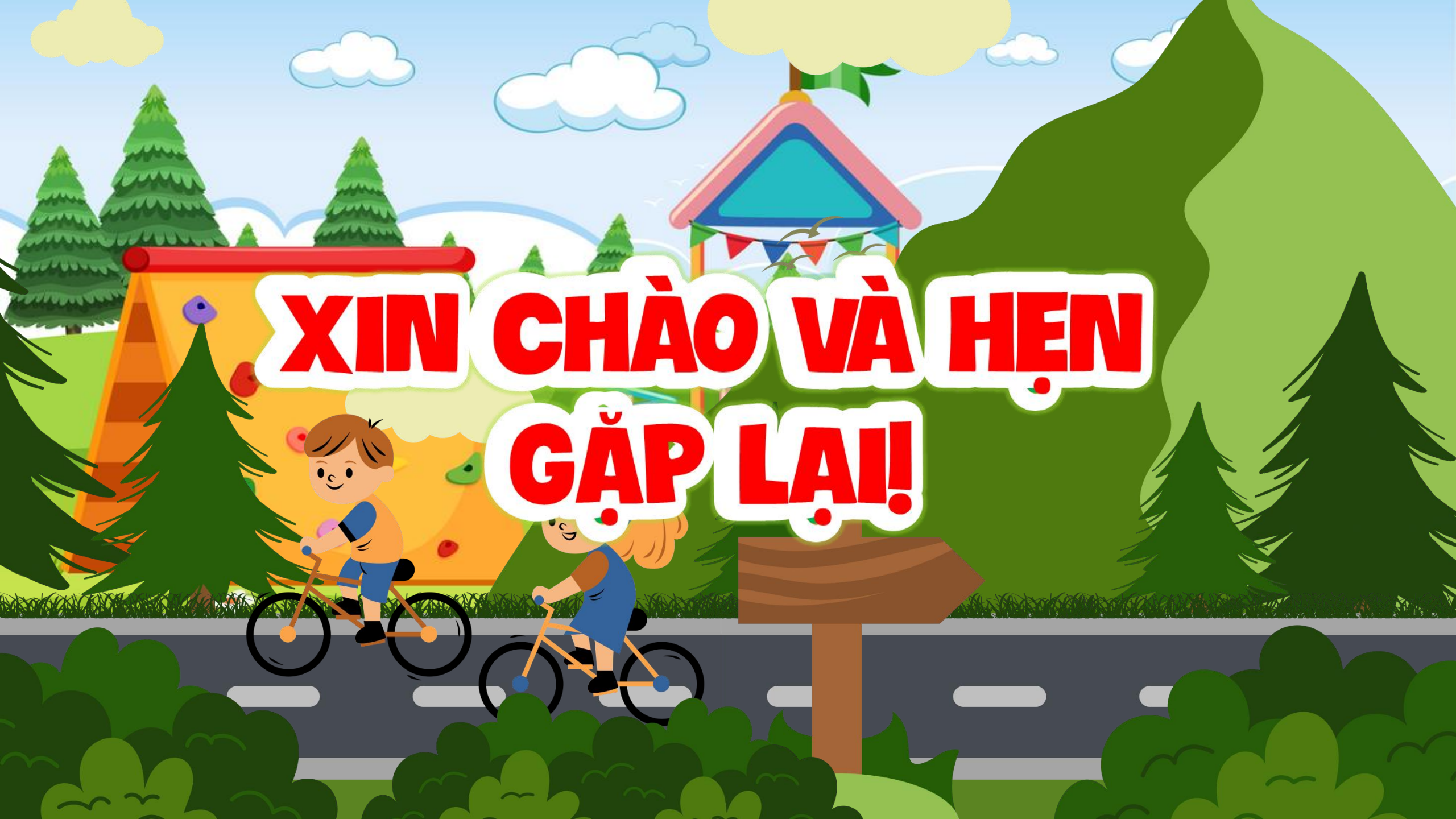
XIN CHÀO VÀ HẸN
GẶP LẠI!